Name _____

Tens

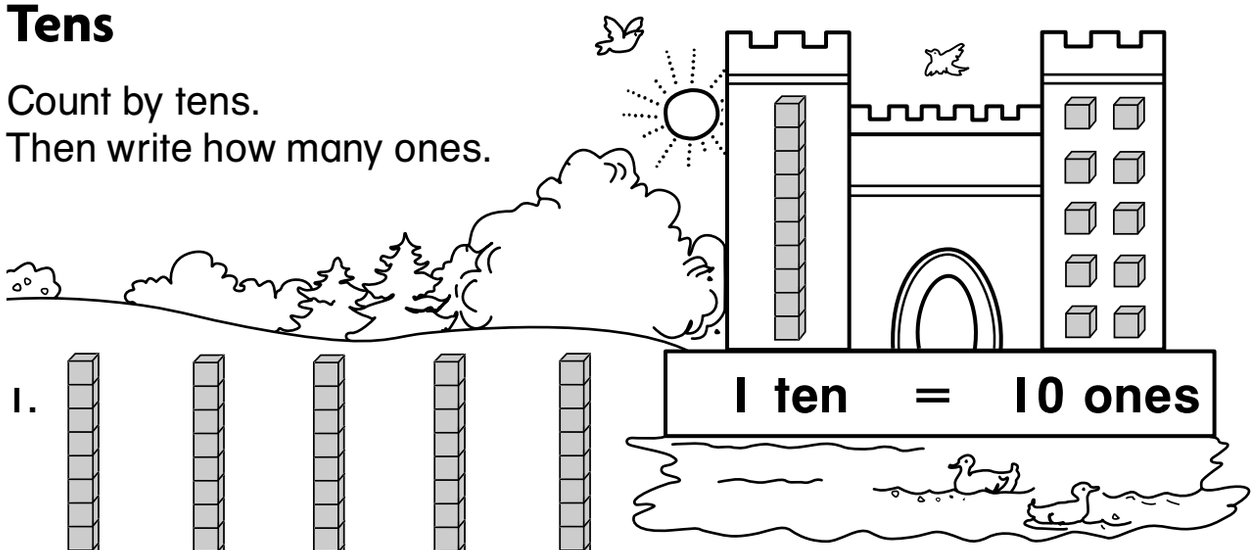

Count by tens.
Then write how many ones.

1.

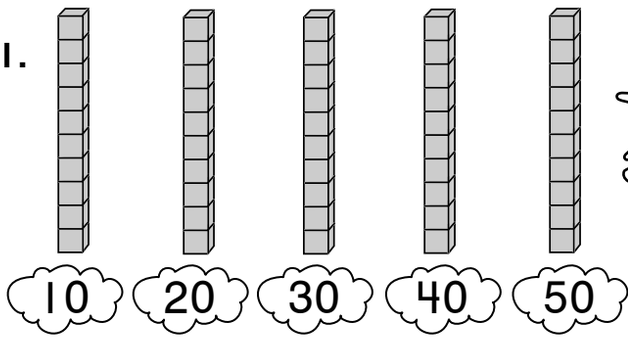

5 tens = 50 ones

2.

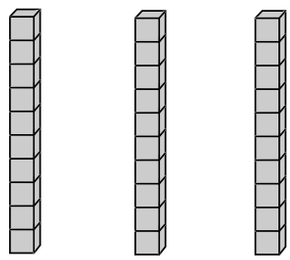

3 tens = _____ ones

3.

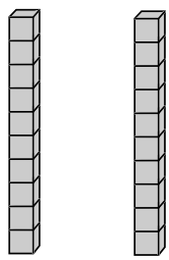

2 tens = _____ ones

4.

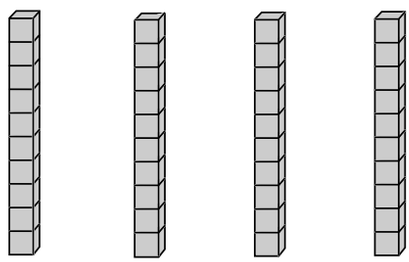

4 tens = _____ ones

© Harcourt

Name _____

Tens

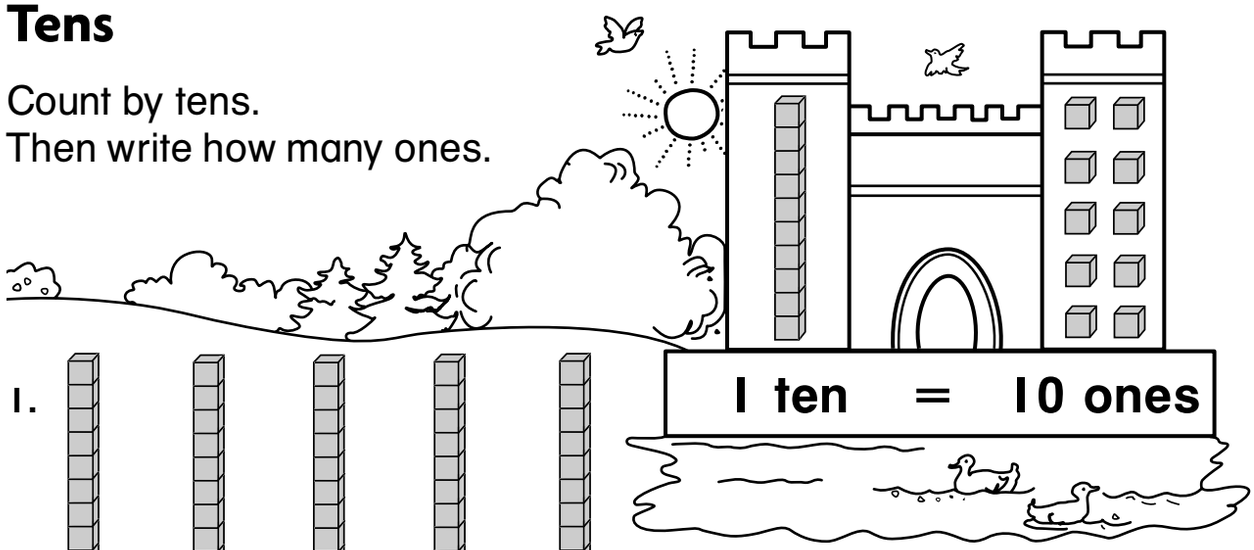

Count by tens.
Then write how many ones.

1.

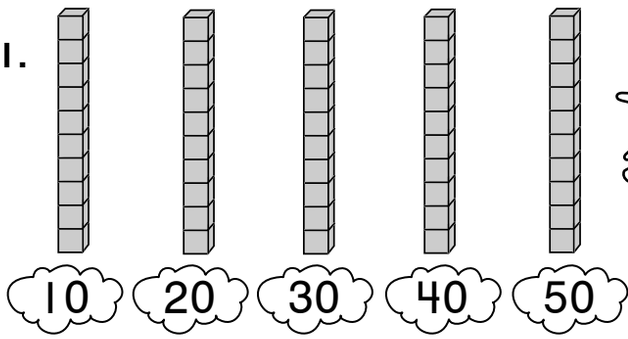

5 tens = 50 ones

2.

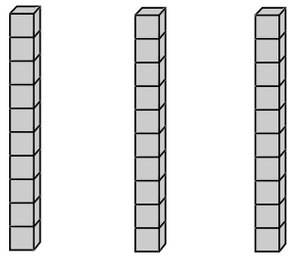

3 tens = 30 ones

3.

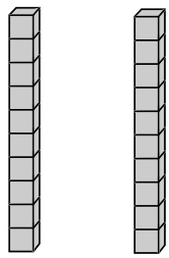

2 tens = 20 ones

4.

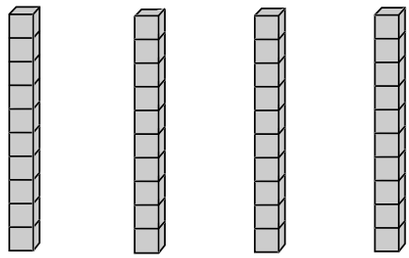

4 tens = 40 ones

© Harcourt