Name _____

More Doubles

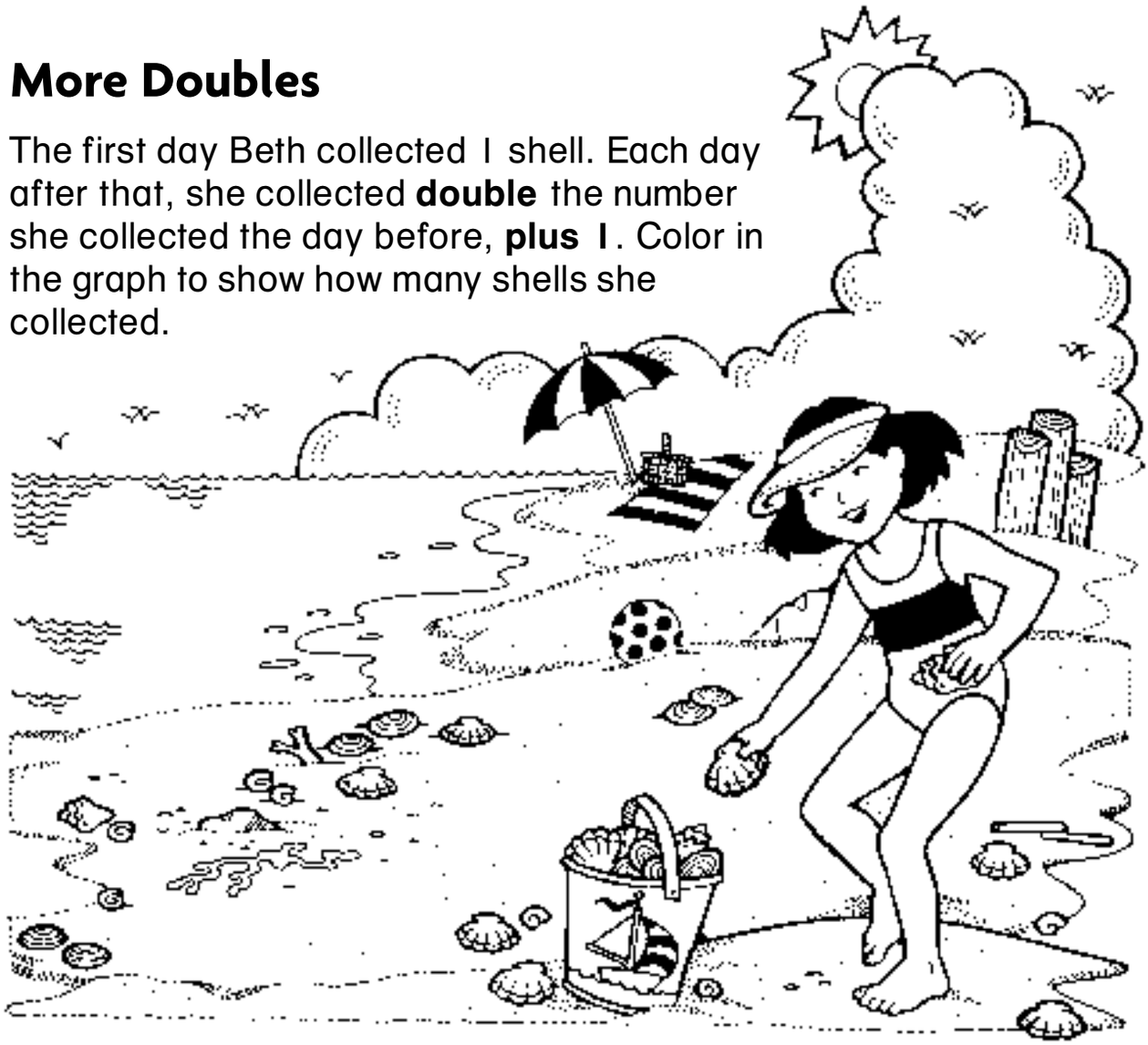

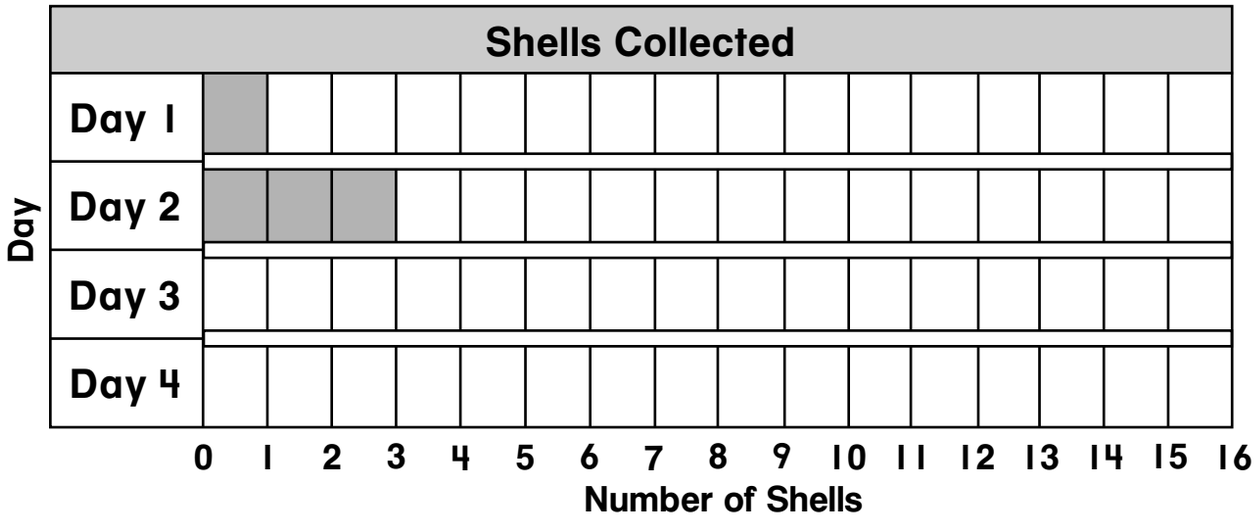

The first day Beth collected 1 shell. Each day after that, she collected **double** the number she collected the day before, **plus 1**. Color in the graph to show how many shells she collected.

How many shells did Beth collect on Day 4? _____ shells

© Harcourt

Name _____

More Doubles

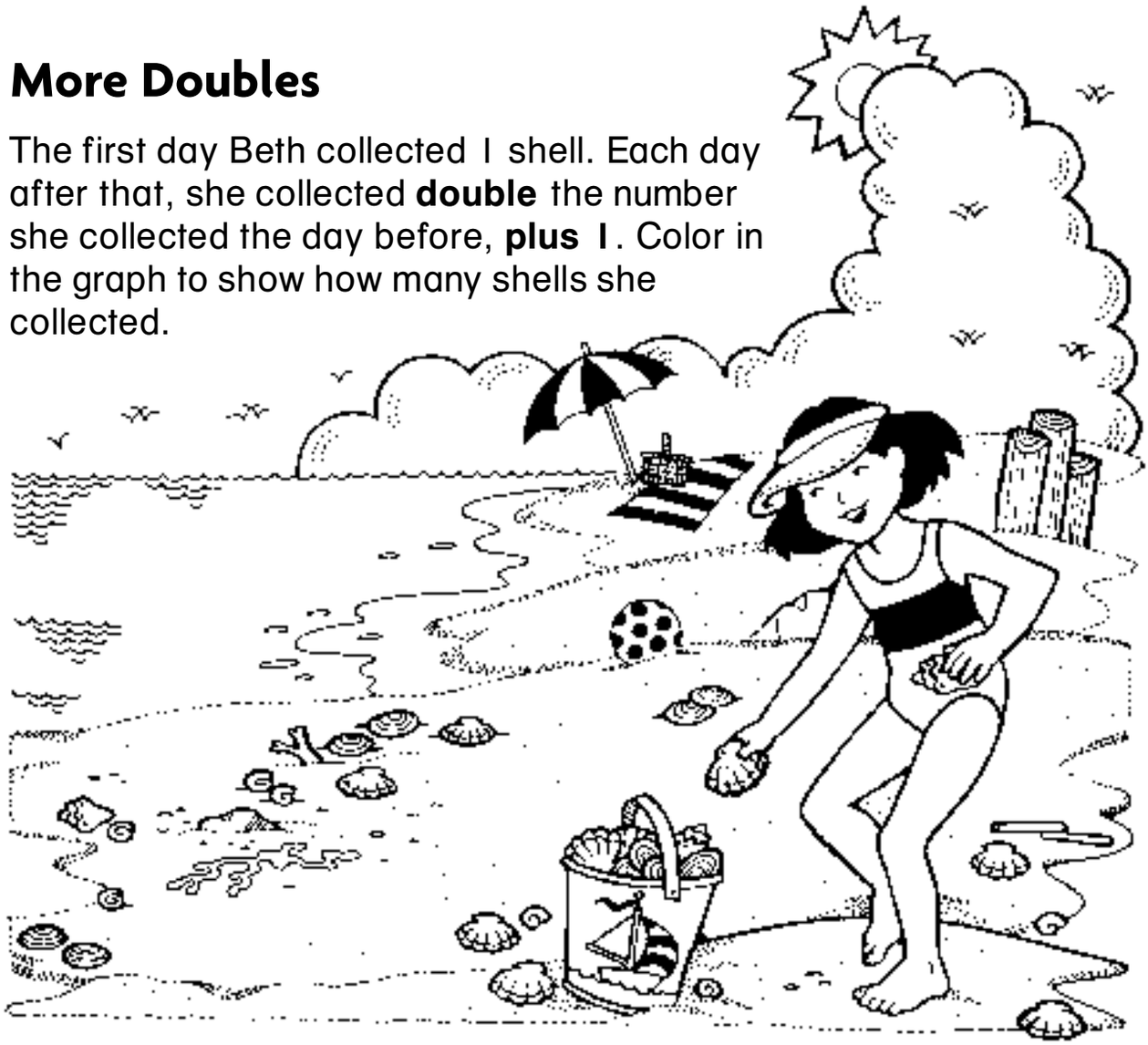

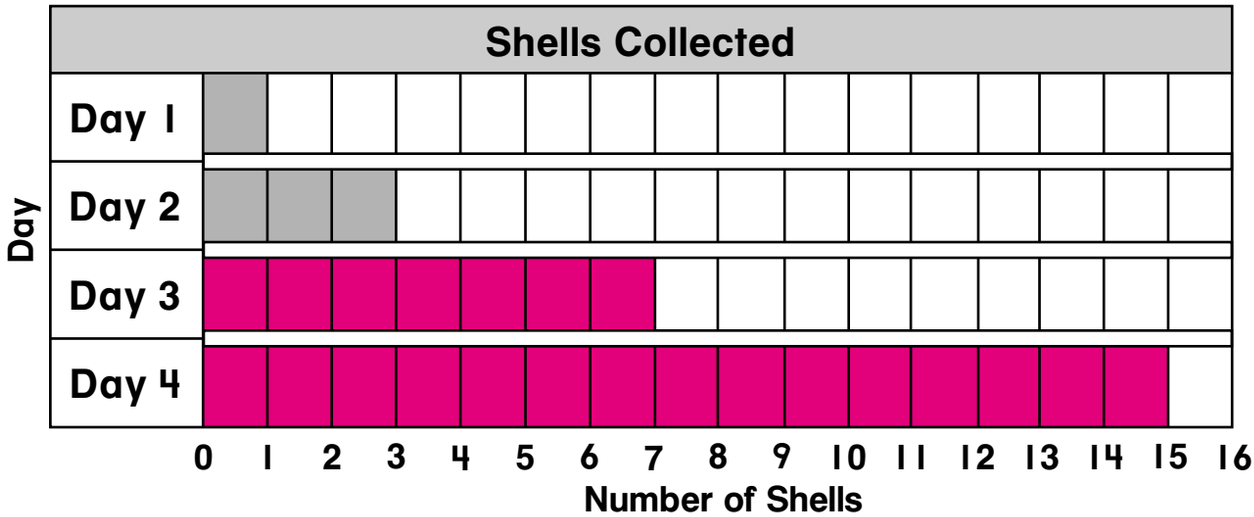

The first day Beth collected 1 shell. Each day after that, she collected **double** the number she collected the day before, **plus 1**. Color in the graph to show how many shells she collected.

How many shells did Beth collect on Day 4? 15 shells

© Harcourt